COMPARING QUANTITIES

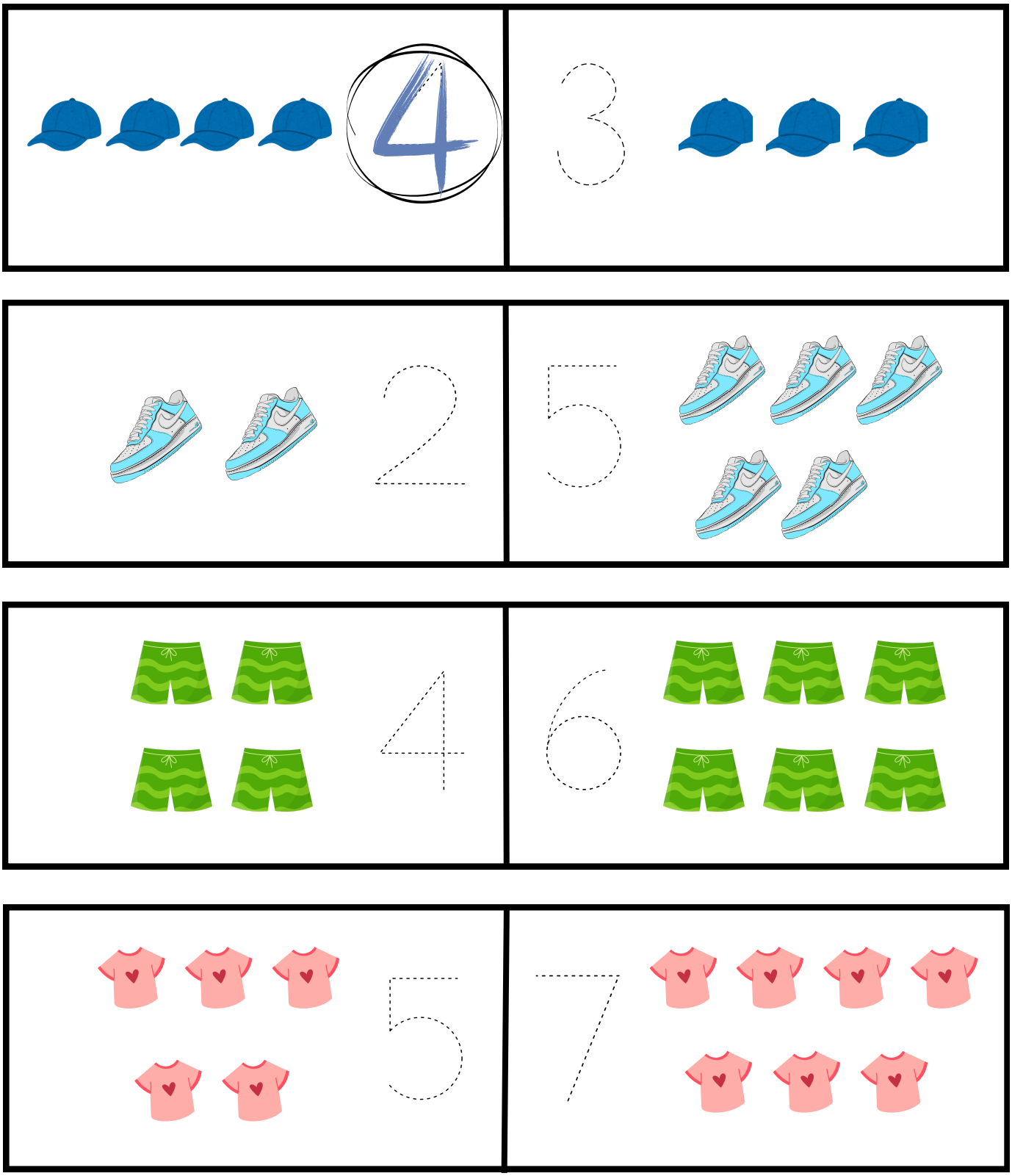

Directions: Look at the two groups of pictures and count how many are in each group. Circle the number that shows which group has <u>more</u> and trace the <u>bigger</u> number.

P.L.E.A.S.E.D. Learning Annex

COMPARING QUANTITIES

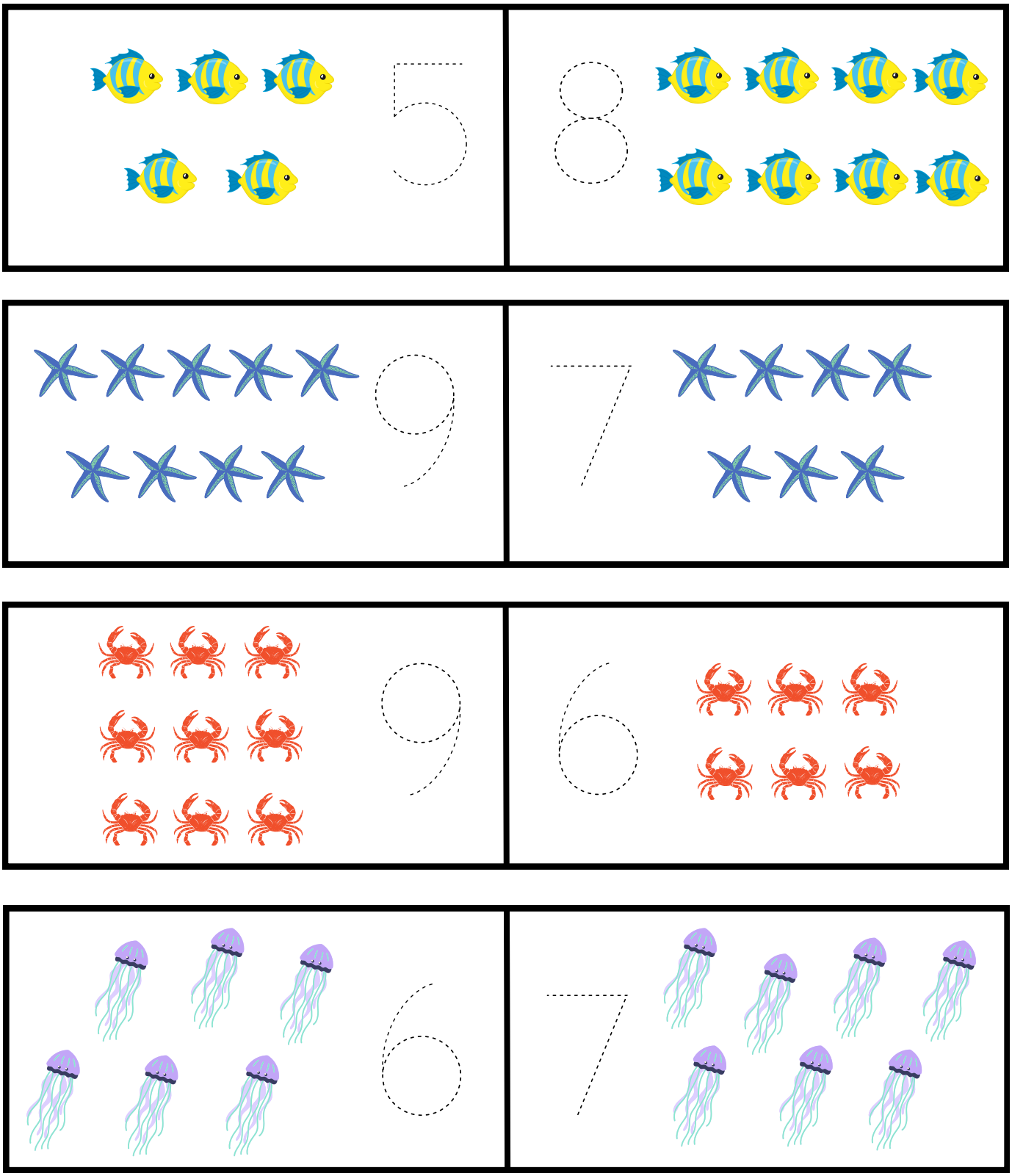

Directions: Look at the two groups of pictures and count how many are in each group. Circle the number that shows which group has <u>less</u> and trace the <u>smaller</u> number.

P.L.E.A.S.E.D. Learning Annex

COMPARING QUANTITIES

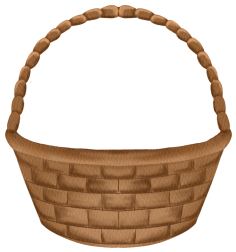

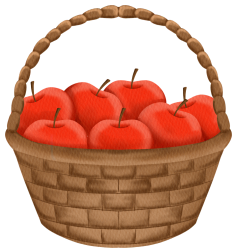

Directions: Look at each pair of numbers. On the left side with the empty basket, circle and trace the number that is less. On the right side with the full basket, circle and trace the number that is more.

6 | 9

2 | 4

5 | 4

5 | 6

7 | 8

7 | 5

3 | 4

9 | 8

P.L.E.A.S.E.D. Learning Annex